EXERCICE 1C.1

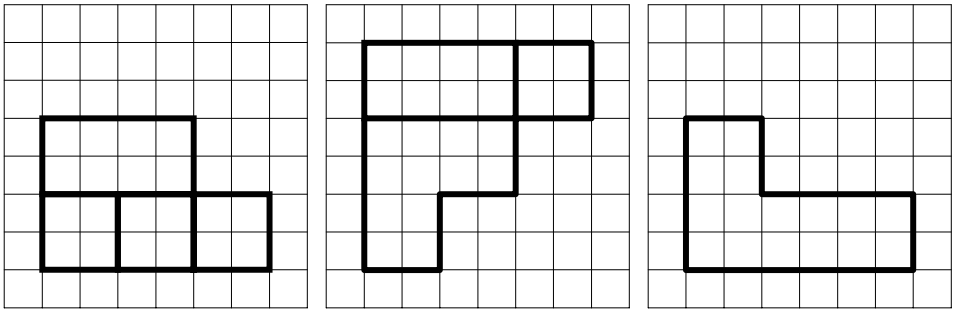

Représenter l'objet en perspective à partir des 3 vues données.

vue de devant **vue de dessus** **vue de gauche**

EXERCICE 1C.2

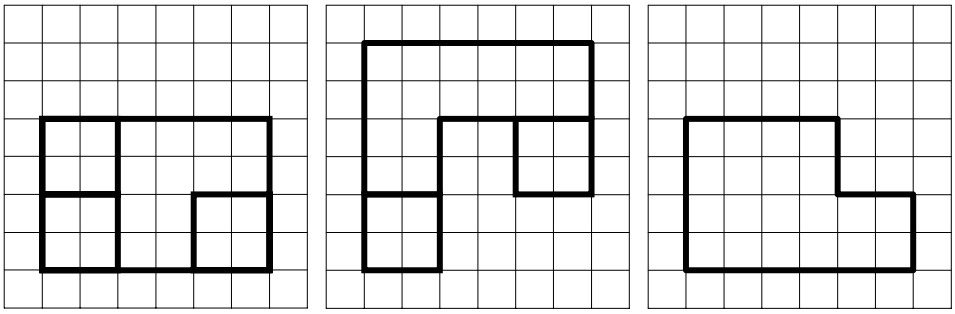

Représenter l'objet en perspective à partir des 3 vues données.

vue de devant **vue de dessus** **vue de gauche**

EXERCICE 1C.3

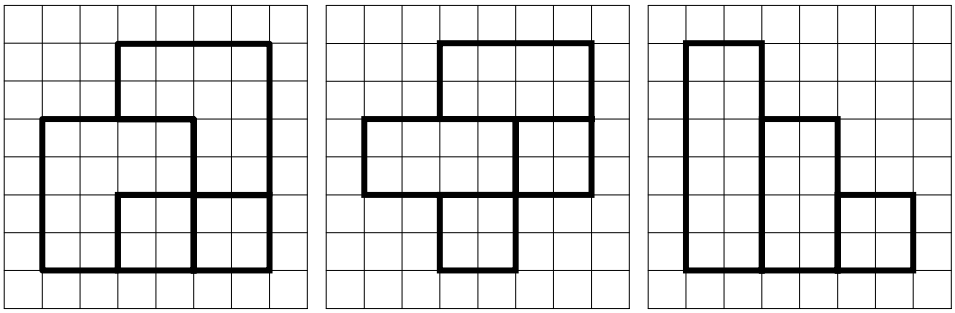

Représenter l'objet en perspective à partir des 3 vues données.

vue de devant **vue de dessus** **vue de gauche**

EXERCICE 1C.4

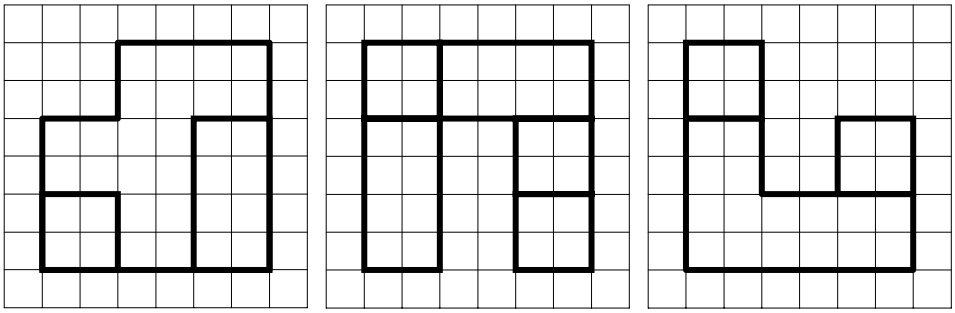

Représenter l'objet en perspective à partir des 3 vues données.

vue de devant **vue de dessus** **vue de gauche**